Name : _____ Score : _____

Base Ten Blocks

Sheet 3

1)

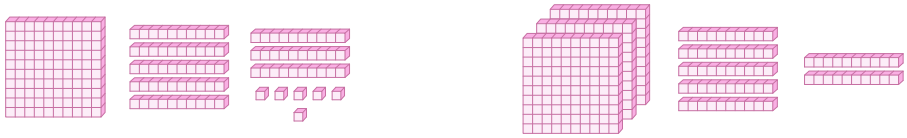

+ =

2)

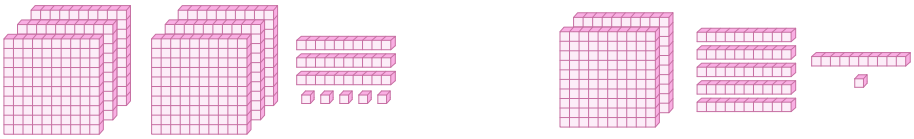

+ =

3)

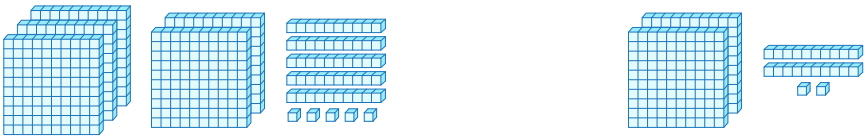

+ =

4)

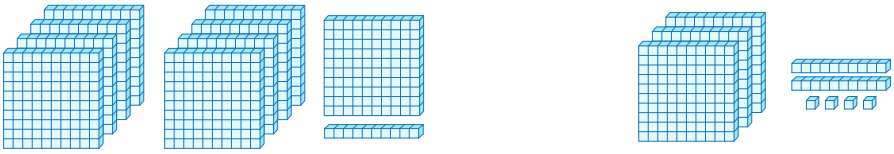

+ =

5)

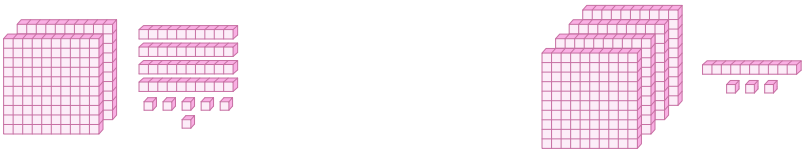

+ =

https://www.IITianAcademy.com

Name : _____ **Answer Key** Score : _____

Base Ten Blocks

Sheet 3

1)

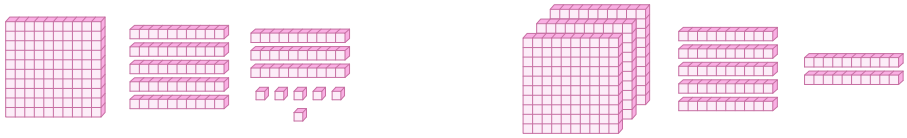

186 + 370 = 556

2)

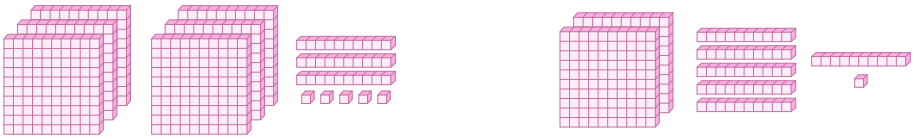

635 + 261 = 896

3)

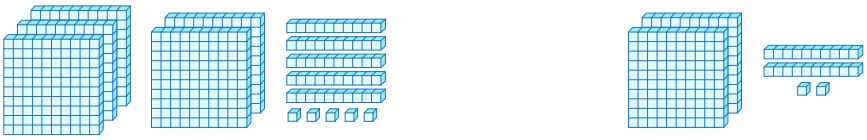

555 + 222 = 777

4)

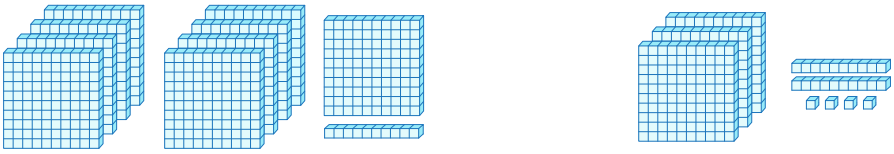

910 + 324 = 1234

5)

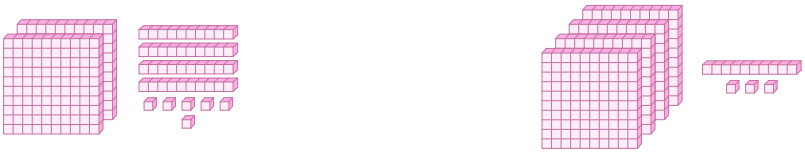

246 + 413 = 659