# Number Lines: Sum up to 20

https://www.IITianAcademy.com

Name: _____ Score: _____

Look at the number lines and complete the addition sentences.

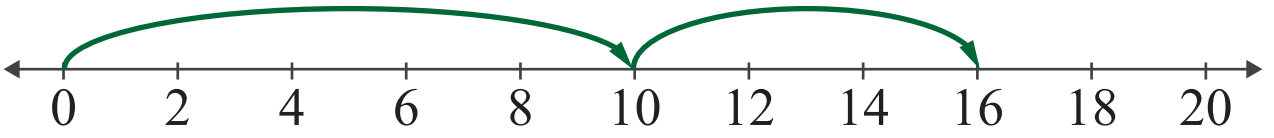


☐ + ☐ = ☐

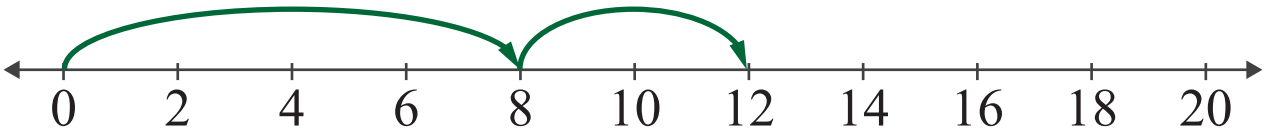


☐ + ☐ = ☐

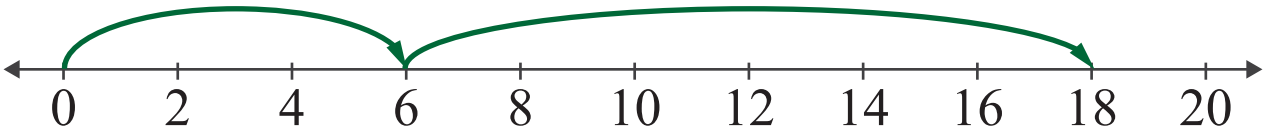


☐ + ☐ = ☐

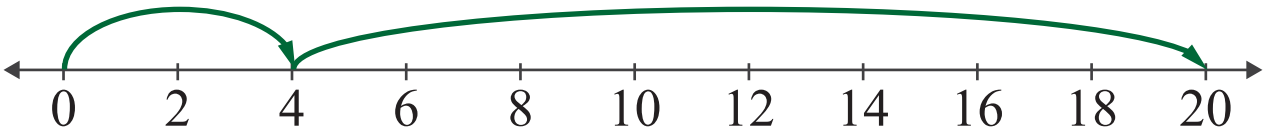


☐ + ☐ = ☐

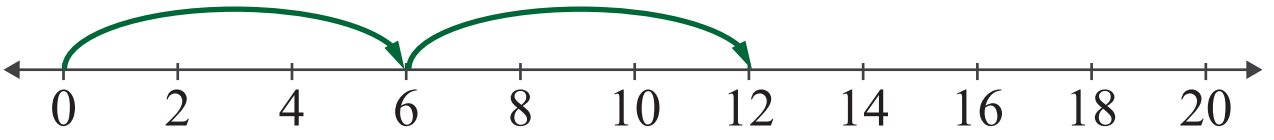


☐ + ☐ = ☐

https://www.IITianAcademy.com

https://www.IITianAcademy.com

# Answers

Look at the number lines and complete the addition sentences.

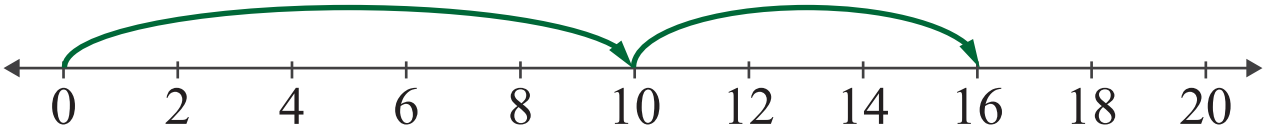


10 + 6 = 16

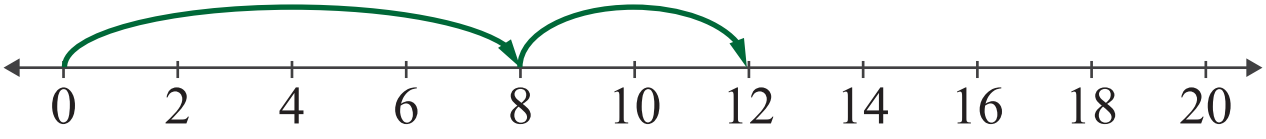


8 + 4 = 12

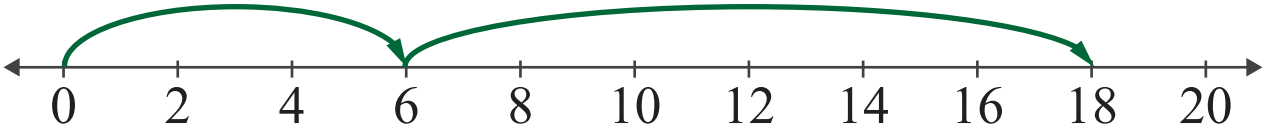


6 + 12 = 18

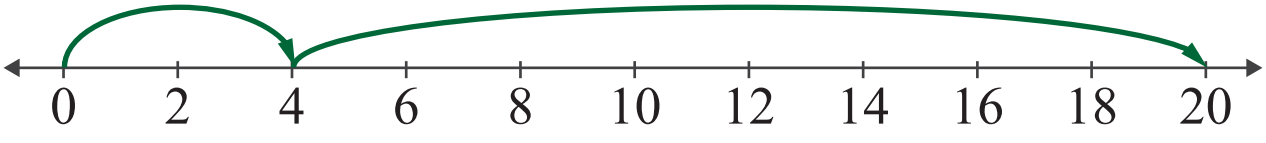


4 + 16 = 20

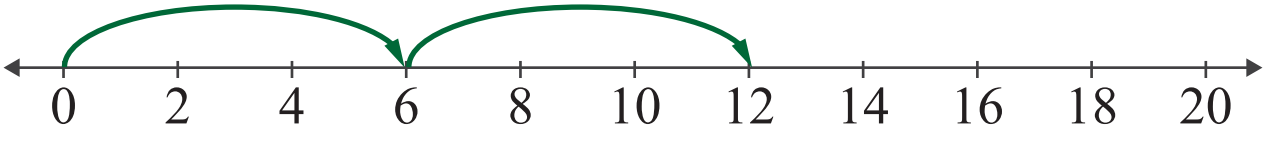


6 + 6 = 12

https://www.IITianAcademy.com