Name : _____ https://www.IITianAcademy.com Score : _____

Base Ten Blocks

1)

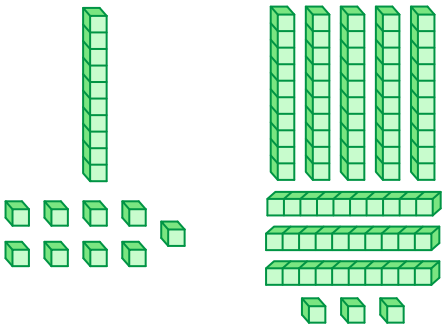

☐ + ☐ = ☐

2)

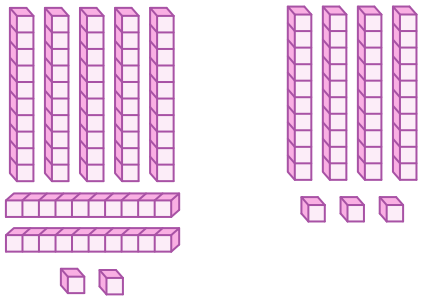

☐ + ☐ = ☐

3)

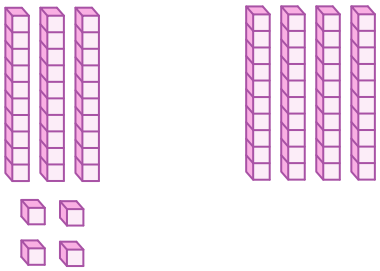

☐ + ☐ = ☐

4)

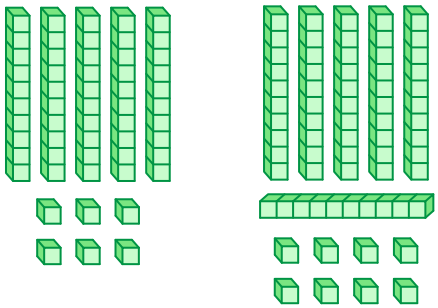

☐ + ☐ = ☐

5)

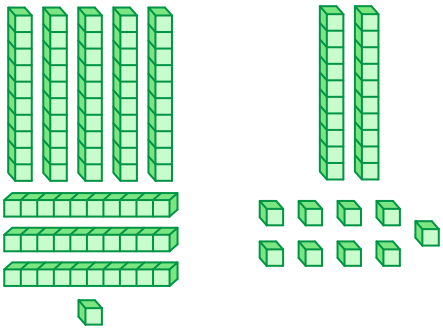

☐ + ☐ = ☐

6)

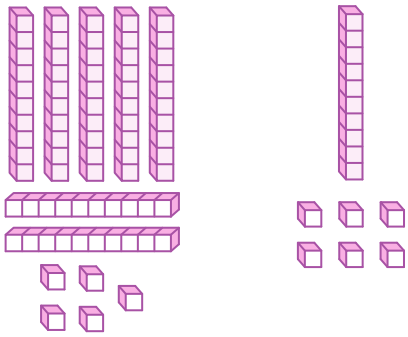

☐ + ☐ = ☐

7)

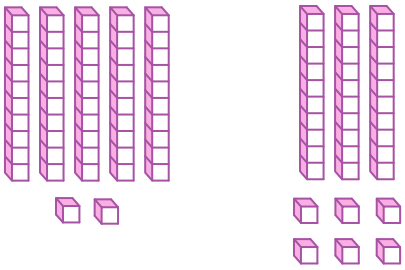

☐ + ☐ = ☐

8)

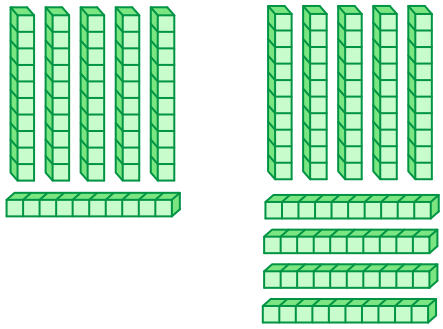

☐ + ☐ = ☐

https://www.IITianAcademy.com

Name : _____

https://www.IITianAcademy.com

Answer Key

Score : _____

Base Ten Blocks

1)

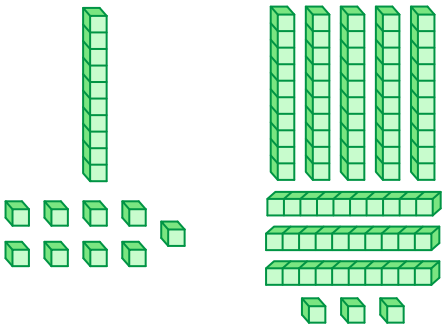

19 + 83 = 102

2)

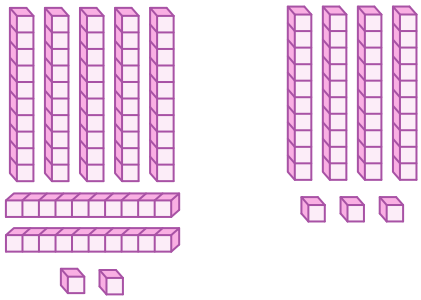

72 + 43 = 115

3)

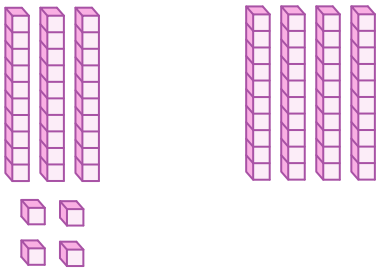

34 + 40 = 74

4)

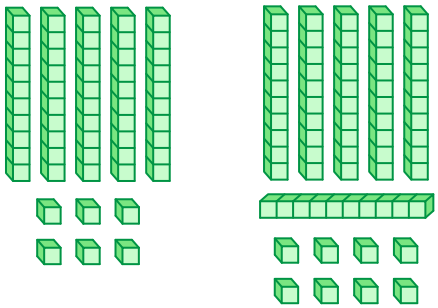

56 + 68 = 124

5)

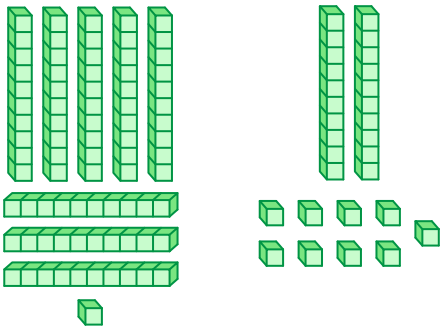

81 + 29 = 110

6)

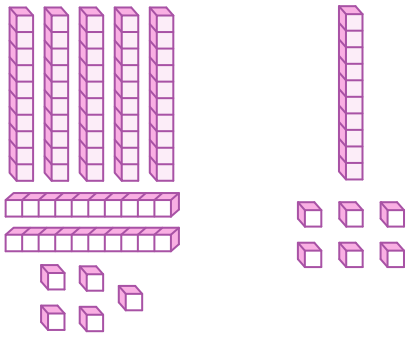

75 + 16 = 91

7)

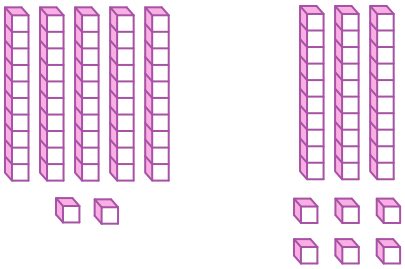

52 + 36 = 88

8)

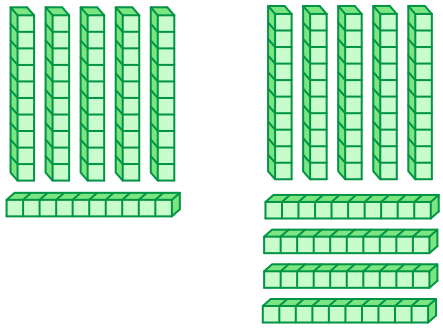

60 + 90 = 150

https://www.IITianAcademy.com