Name : _____

https://www.IITianAcademy.com

Ordering Numbers

A) Order the numbers from least to greatest.

1)

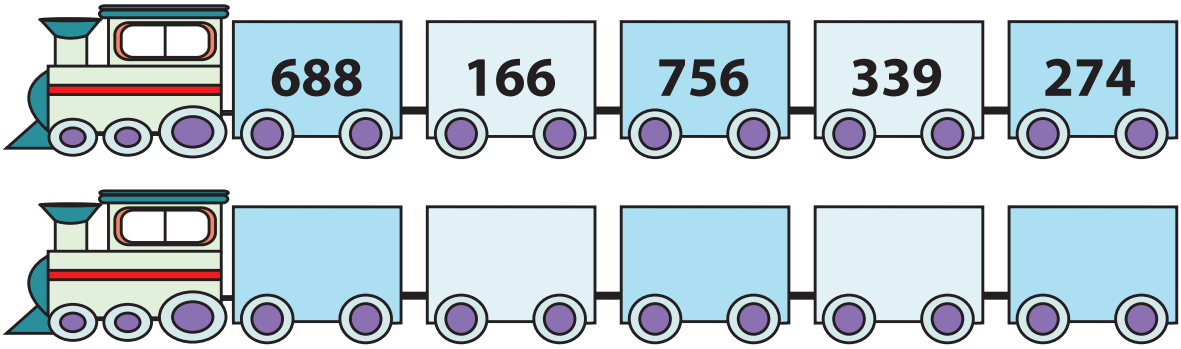

2)

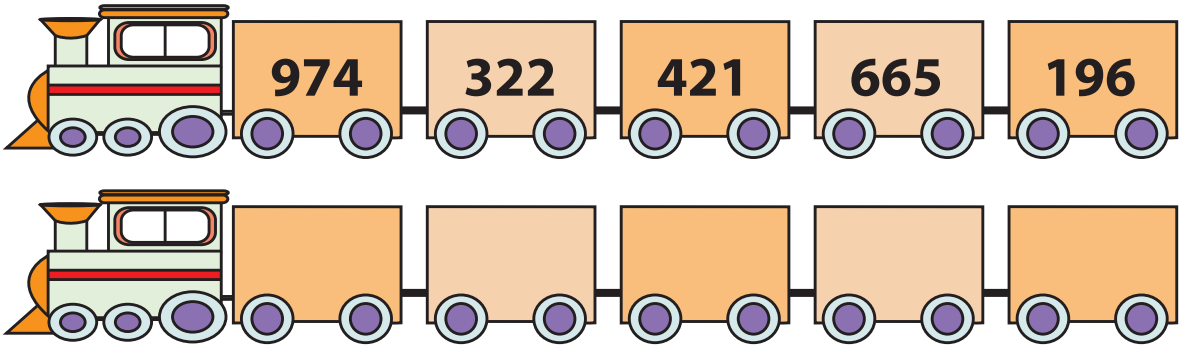

B) Order the numbers from greatest to least.

1)

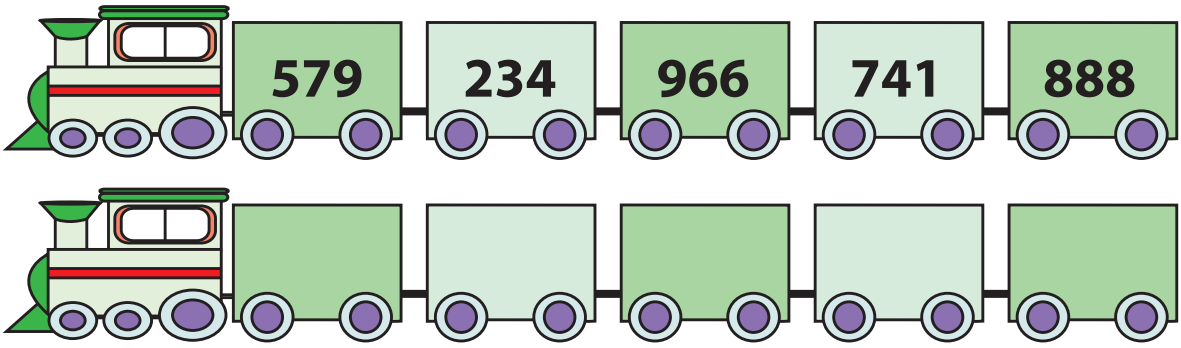

2)

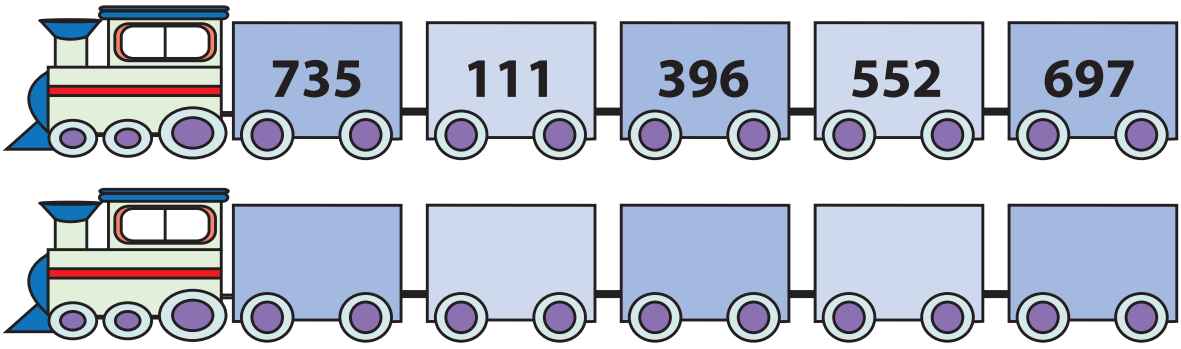

https://www.IITianAcademy.com

Name : _____

https://www.IITianAcademy.com

Answer Key

Ordering Numbers

A) Order the numbers from least to greatest.

1)

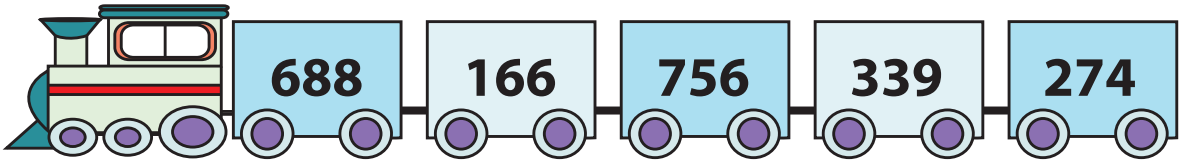

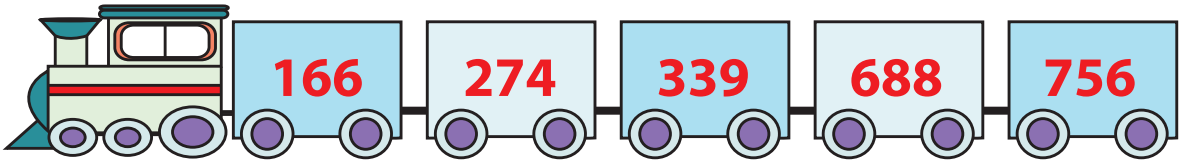

2)

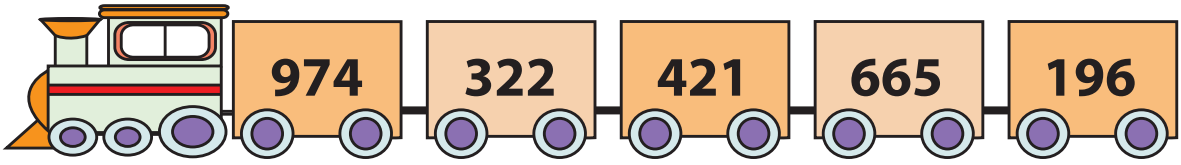

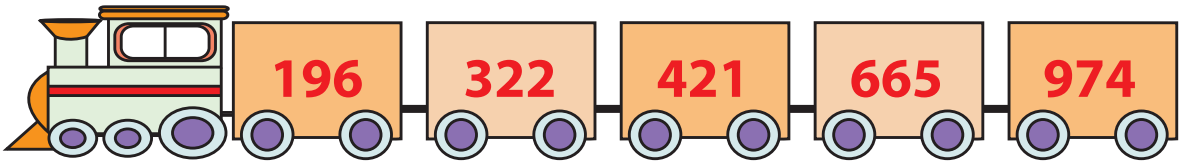

B) Order the numbers from greatest to least.

1)

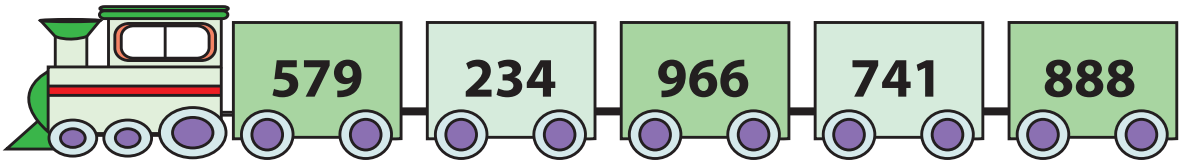

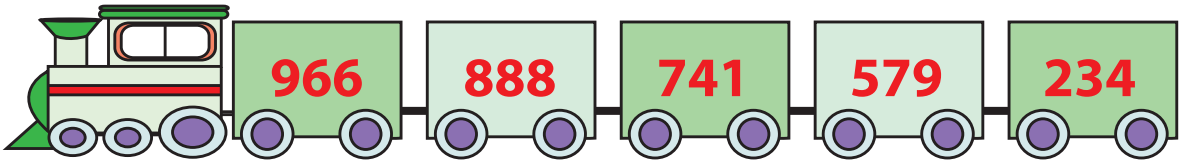

2)

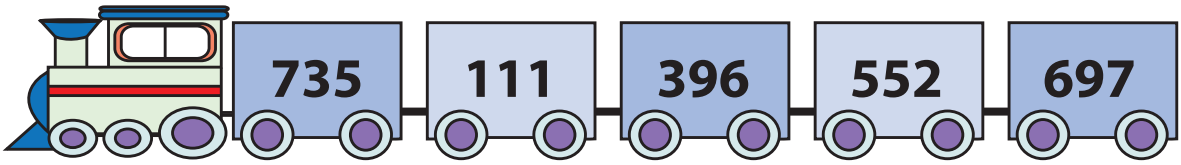

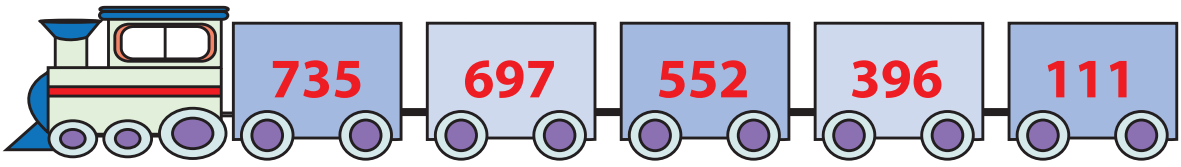

https://www.IITianAcademy.com